Teddy Bears' Piggy Banks

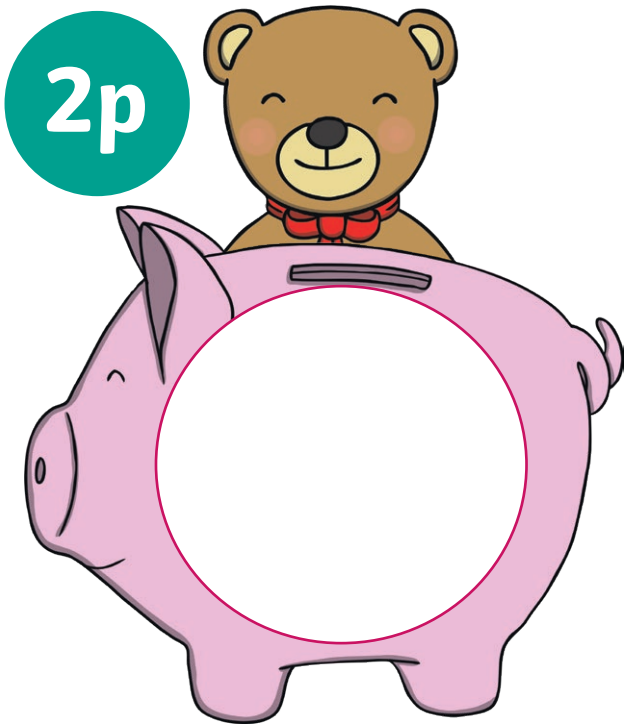

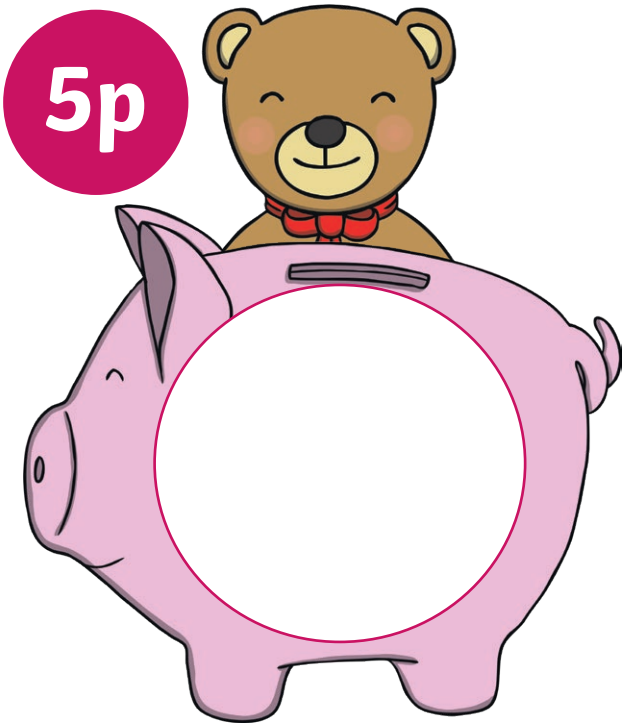

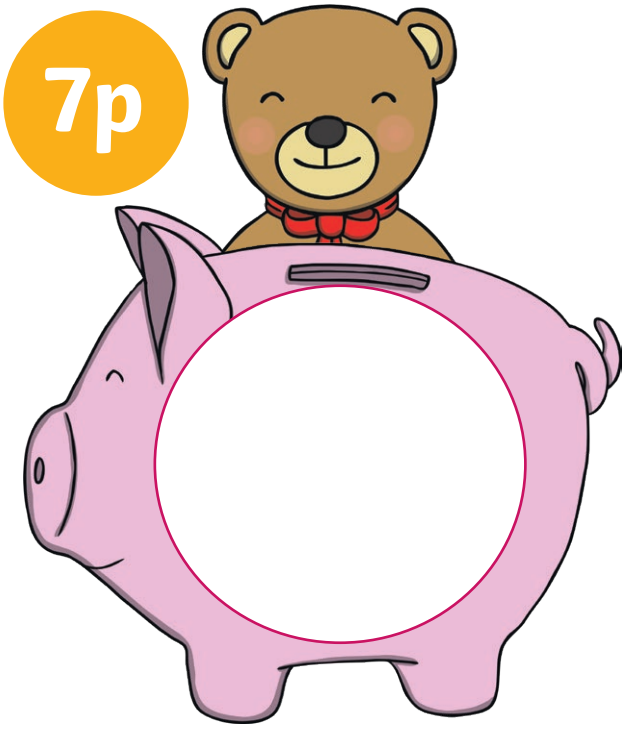

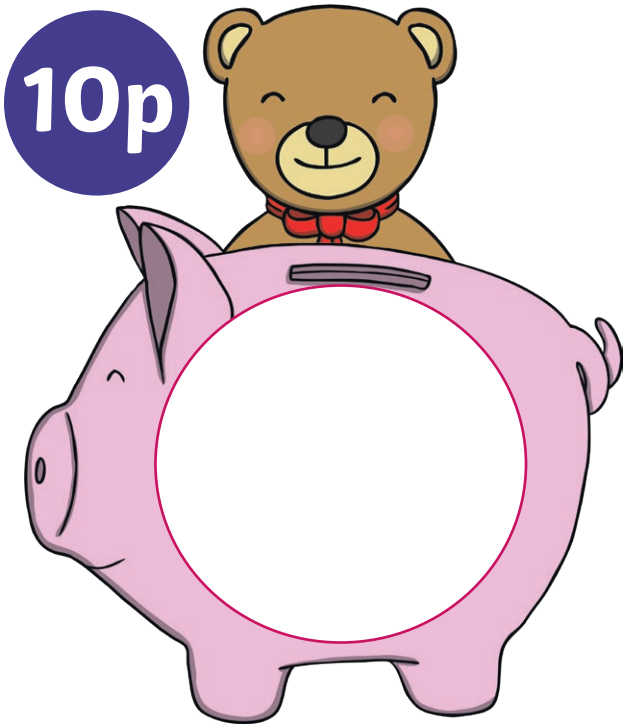

Each teddy has a different amount of money in their piggy bank, but the coins are all mixed together! Can you use the coins to put the correct amount back into each piggy bank?

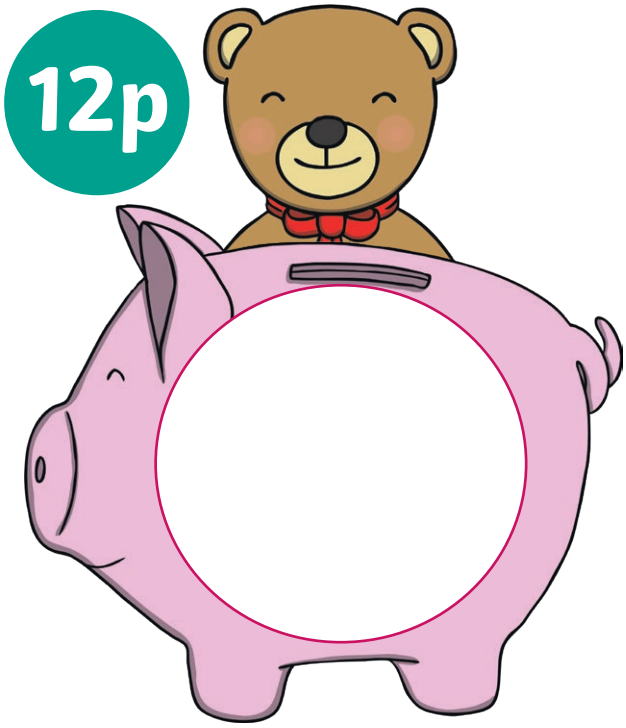

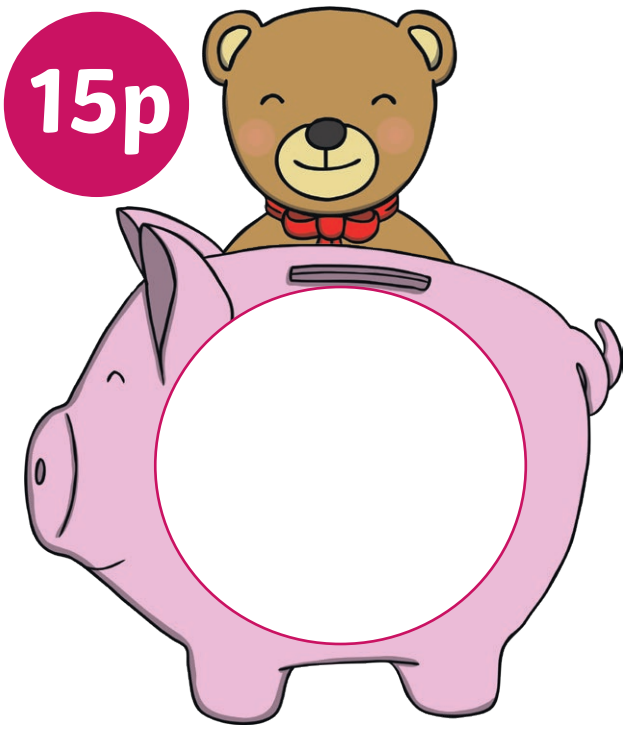

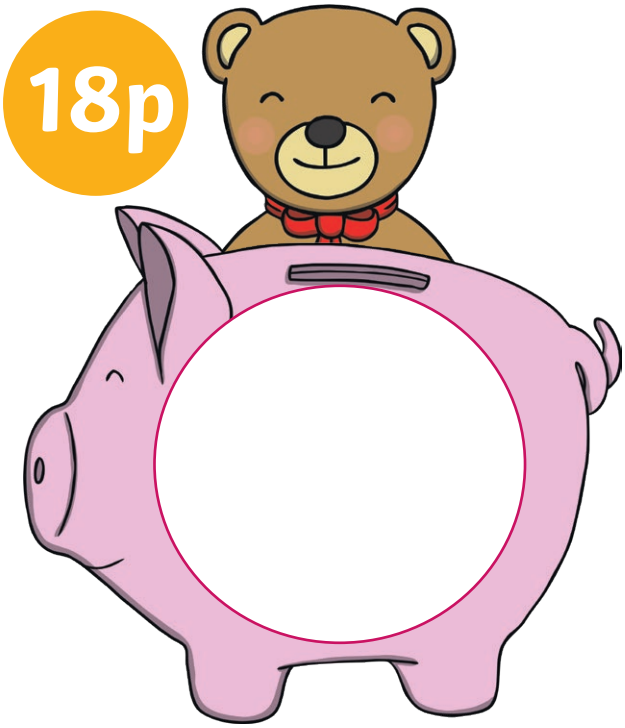

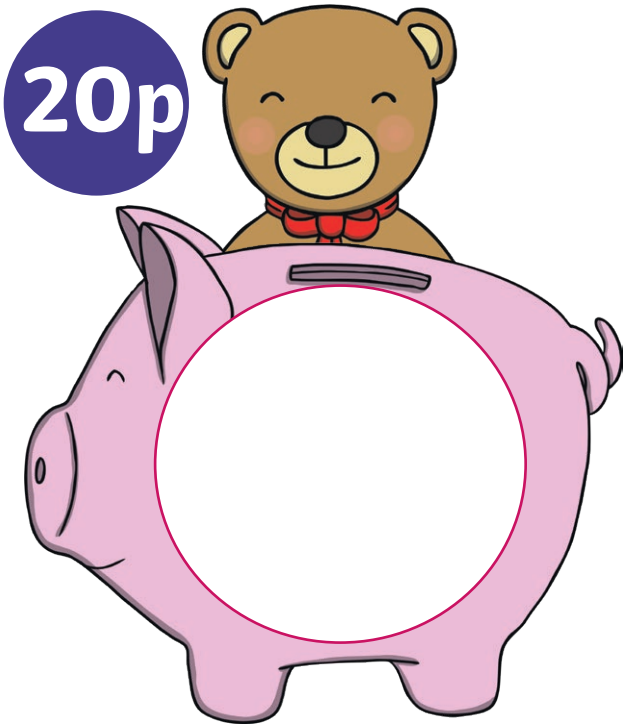

Does each teddy have the right amount of money? How do you know? Which coins did you use?

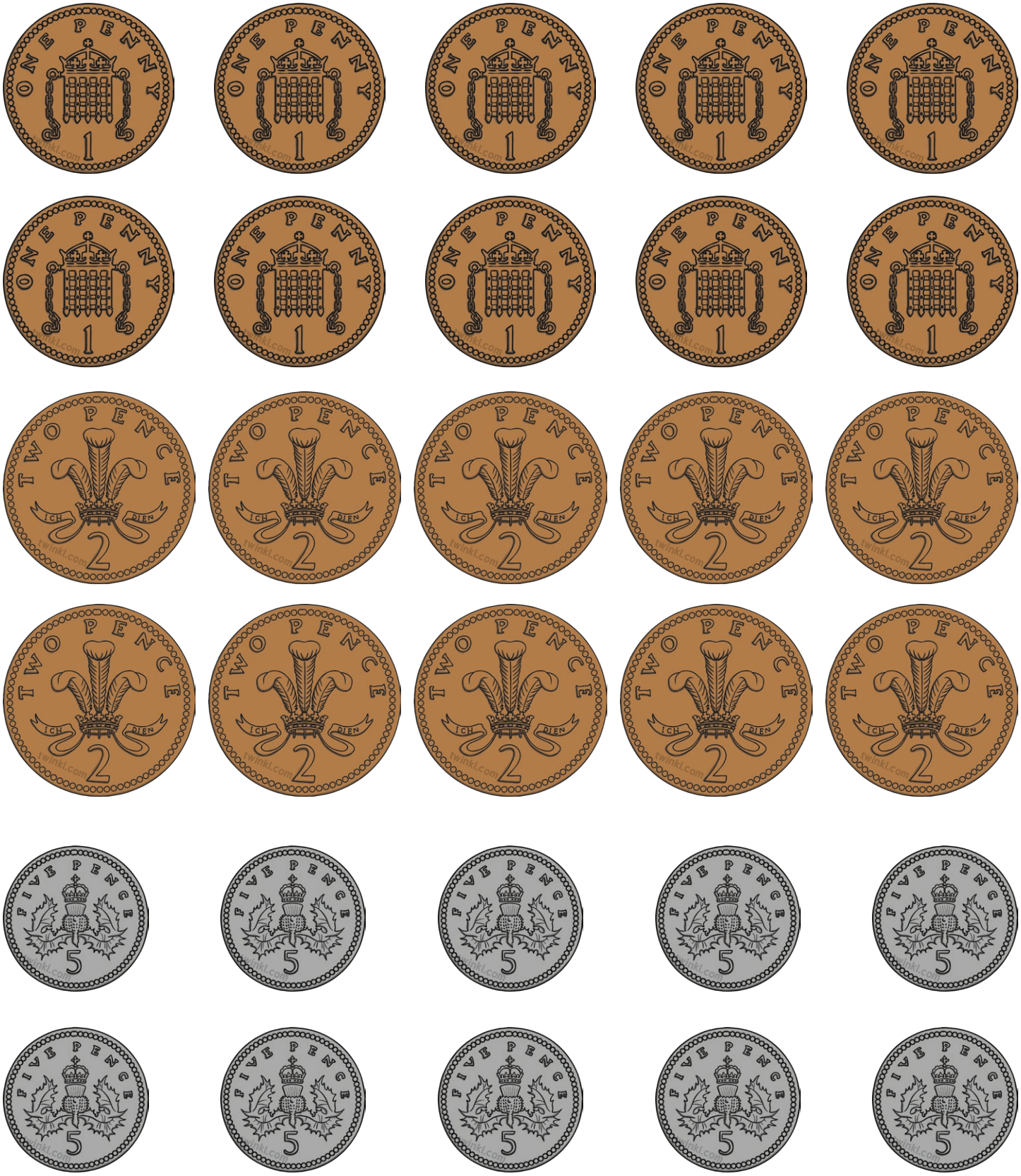

Does each teddy have the right amount of money? How do you know? Which coins did you use?

ONE PENNY
1
TWO PENCE
ICH DIEN
2
FIVE PENCE
5

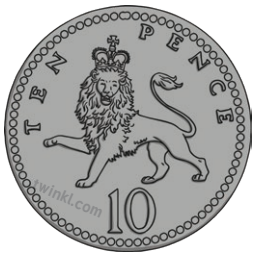
TEN PENCE
10

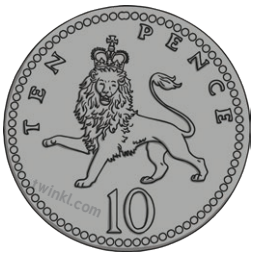
TEN PENCE
10

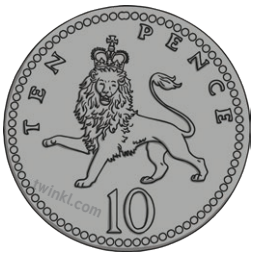
TEN PENCE
10

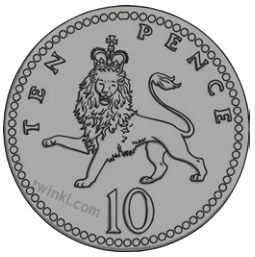
TEN PENCE
10

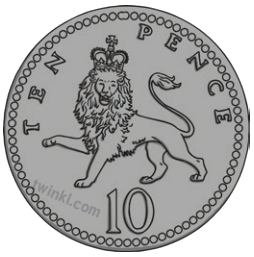
TEN PENCE
10

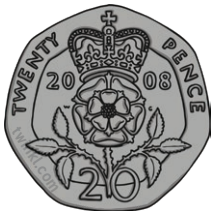
TWENTY PENCE
2008
20

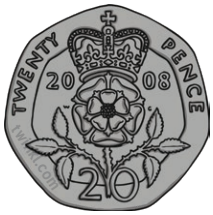
TWENTY PENCE
2008
20

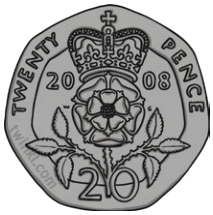
TWENTY PENCE
2008
20

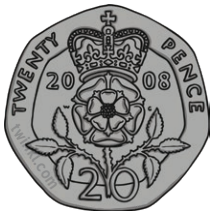
TWENTY PENCE
2008
20

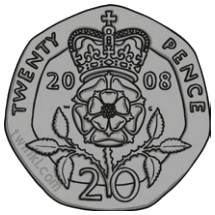
TWENTY PENCE
2008
20